เฉลยแบบฝึกทักษะที่ 3

การเขียนตัวเลขแสดงจำนวนสิ่งของตั้งแต่สองกลุ่มขึ้นไป

1

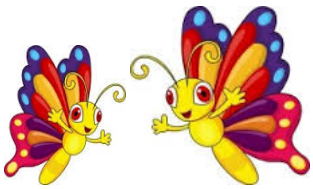

๒

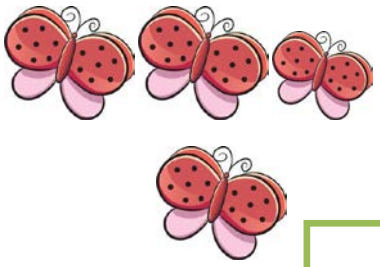

๔

ตอบ ๖

2

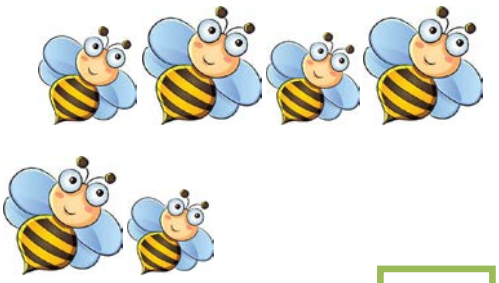

๖

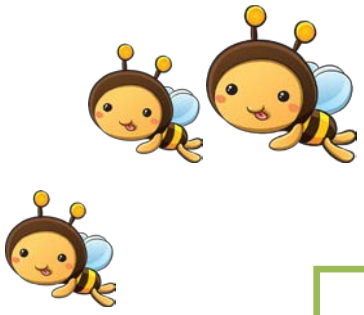

๓

ตอบ ๙

3

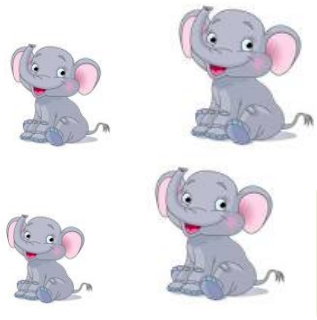

๔

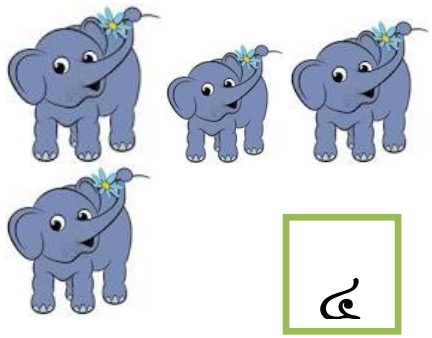

๔

ตอบ ๘

4

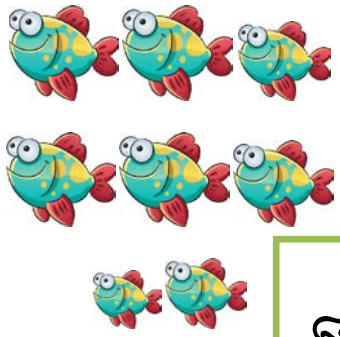

๘

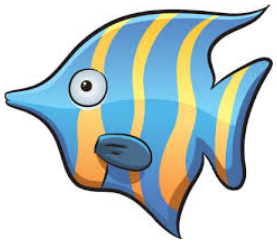

๑

ตอบ ๙

5

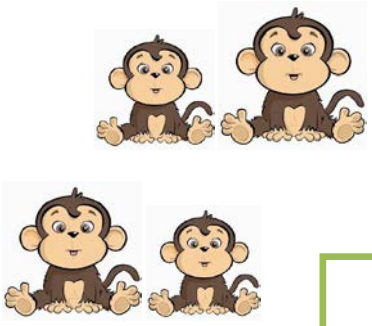

๔

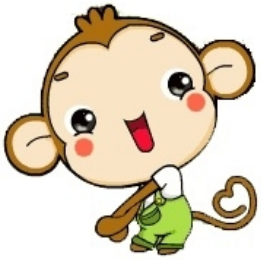

๑

ตอบ ๕

6

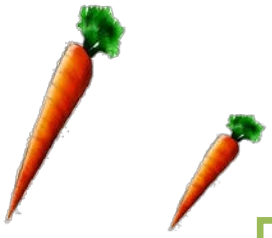

๒

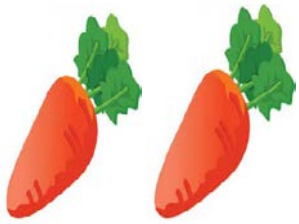

๒

ตอบ ๔

7

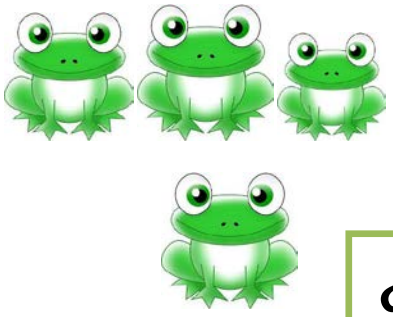

๔

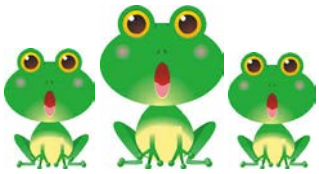

๓

ตอบ ๗

8

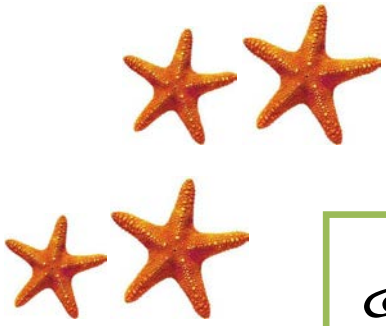

๔

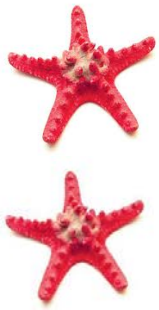

๒

ตอบ ๖

9

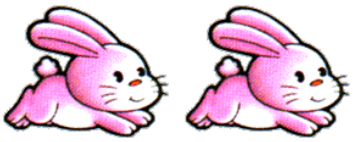

๒

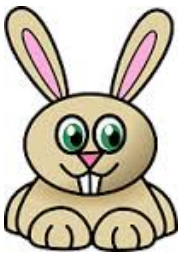

๑

ตอบ ๓

10

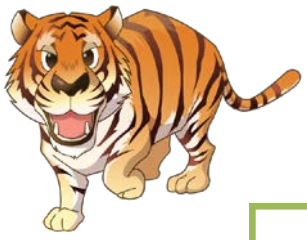

๑

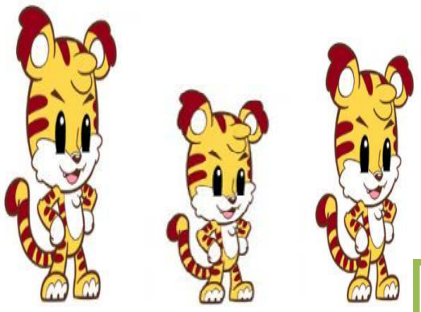

๓

ตอบ ๔